Cvičenie 22/3

Úloha cvičenia:

1. Navrhnite 6 obvodov s hradlami IO MH7400 a MH7401.
2. Určite log stav na výstupe pri oboch možnostiach na vstupe.
3. Overte zistený predpoklad na zapojení.

1.

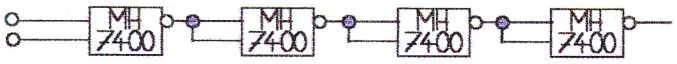

A	B		Y
0	0		0
0	1		0
1	0		0
1	1		1

2.

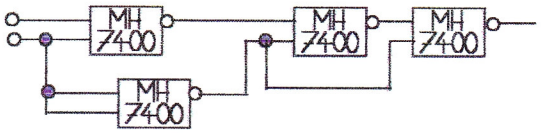

A	B		Y
0	0		1
0	1		1
1	0		1
1	1		1

3.

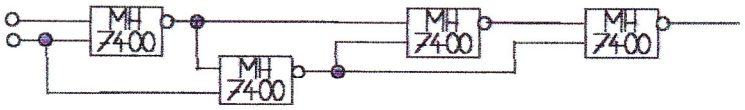

A	B		Y
0	0		1
0	1		1
1	0		1
1	1		0

Cvičenie 22/3

4.

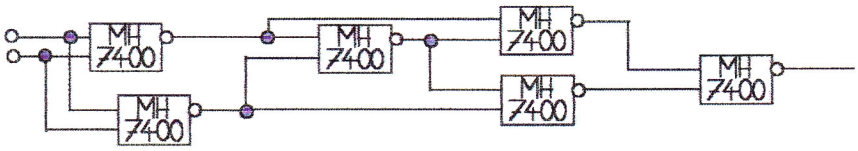

A	B		Y
0	0		0
0	1		0
1	0		0
1	1		0

5.

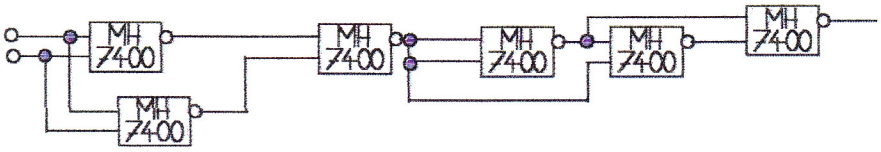

A	B		Y
0	0		0
0	1		0
1	0		0
1	1		1

6.

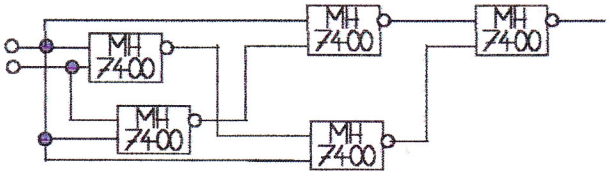

A	B		Y
0	0		0
0	1		0
1	0		1
1	1		0